Guía de Estudio de Matemática 2° Año

Completa la tabla.

1				5				9	
	12		14			17			20
		23			26		28		
	32	33		35				39	
41			44			47			50
51	52			55			58		
		63			66			69	70
71	72		74			77			80
		83		85			88	89	
	92				96	97	98		

Encierra decenas, pinta y escribe cuantas alcanzaste a hacer.

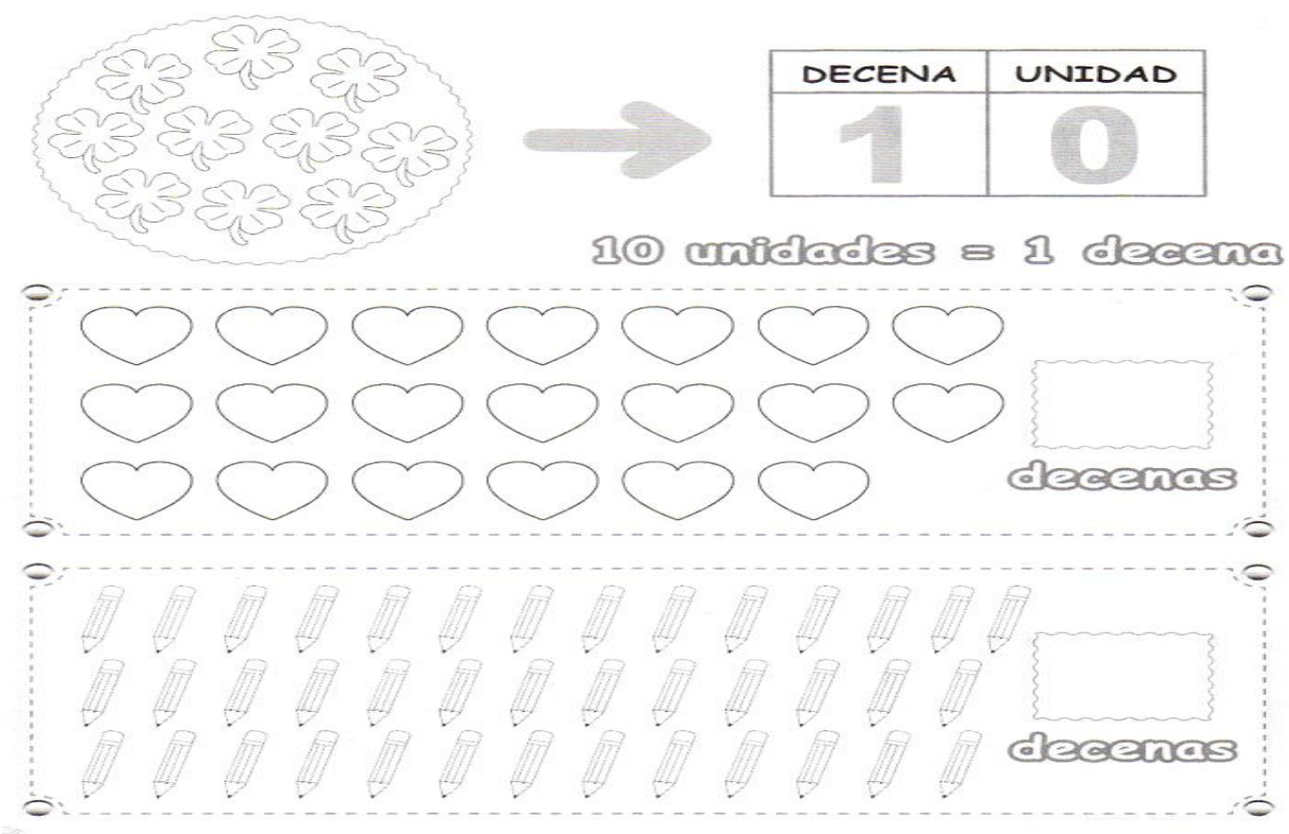

Encierra decenas y escribe el número que se forma.

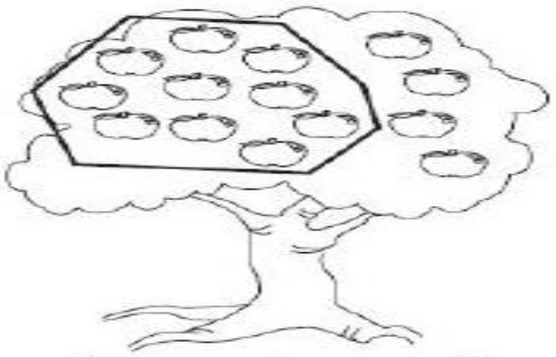

D	U
1	4

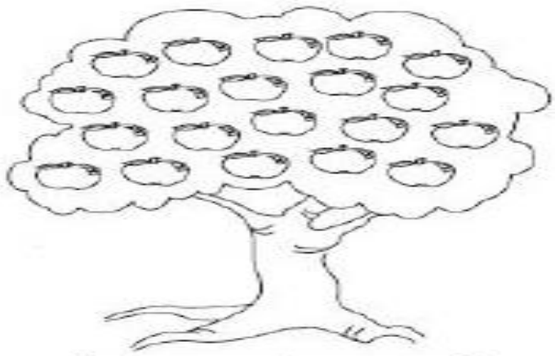

D	U

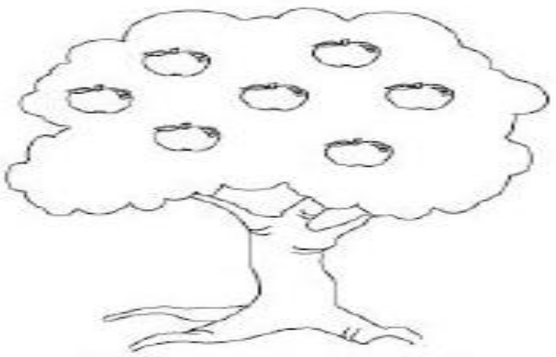

D	U

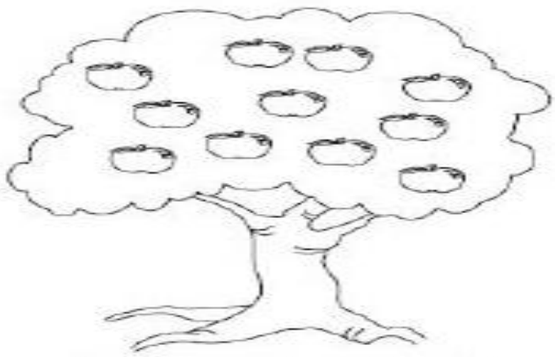

D	U

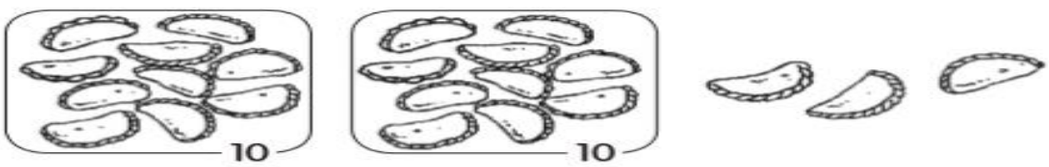

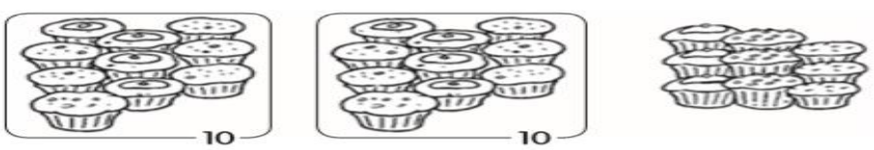

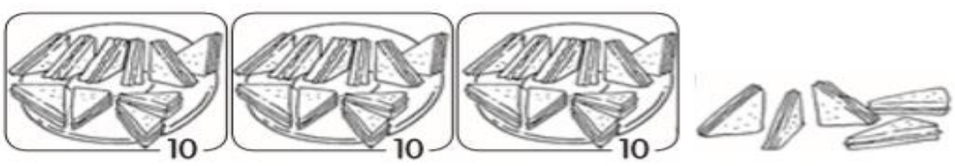

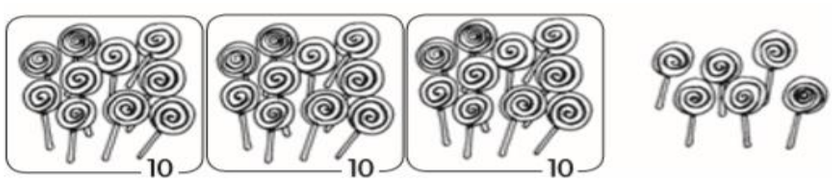

Escribe el número que se formó.